LO: To read and write numbers to 20 05.01.21

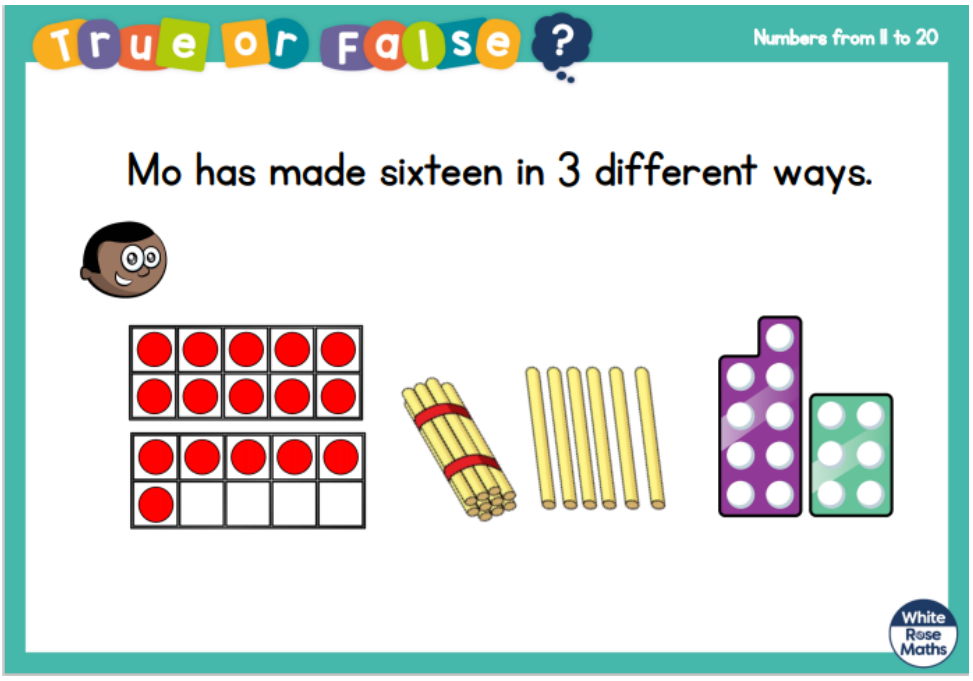

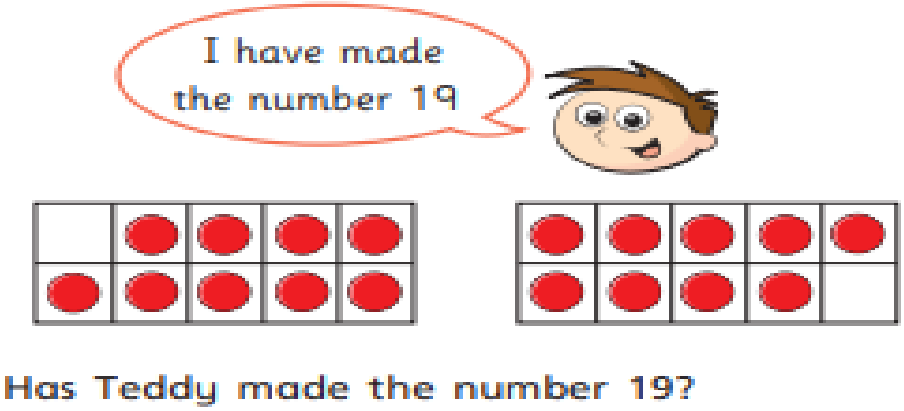

Circle true, or false.

True

False

Explain your answer.

.....

.....

.....

.....

Choose a dice and roll it. What is the number? Write the number in numerals and in words.